Equivalent fractions (1)

1 Shade the bar models to represent the fractions.

a)

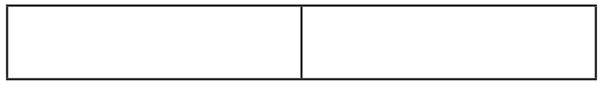

Shade $\frac{1}{2}$ of the bar model.

b)

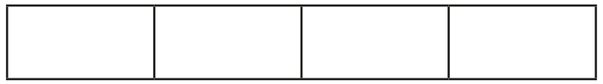

Shade $\frac{2}{4}$ of the bar model.

What do you notice?

2 Complete the equivalent fractions.

a)

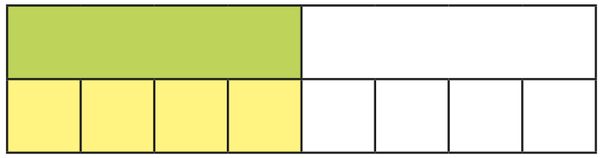

$\frac{1}{2} = \frac{\square}{8}$

b)

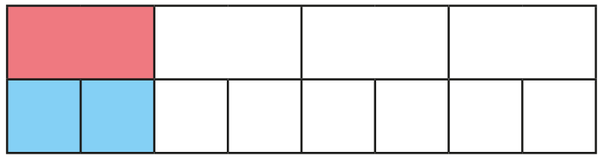

$\frac{1}{4} = \frac{2}{\square}$

c)

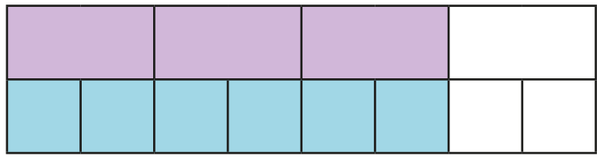

$\frac{3}{4} = \frac{6}{\square}$

3 Shade the bar models to represent the equivalent fractions.

a)

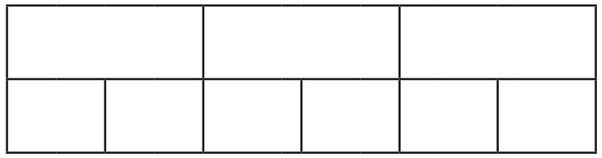

$\frac{1}{3} = \frac{2}{6}$

b)

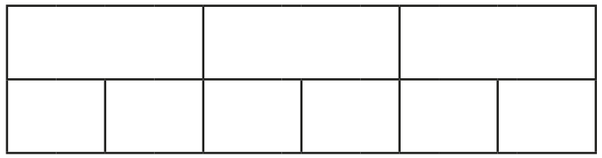

$\frac{2}{3} = \frac{4}{6}$

c)

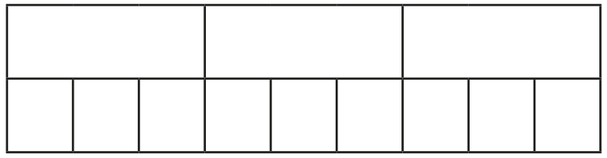

$\frac{1}{3} = \frac{3}{9}$

d)

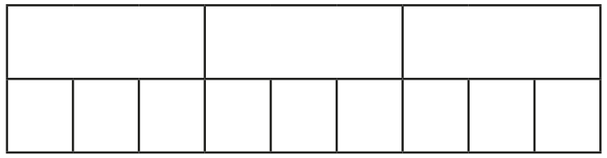

$\frac{2}{3} = \frac{6}{9}$

Can you find any more equivalent fractions using the bar models?

© White Rose Maths 2020

4

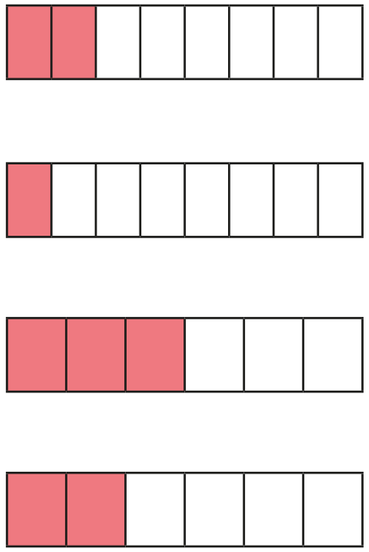

Match each bar model to its equivalent fraction.

$\frac{1}{2}$

$\frac{1}{3}$

$\frac{1}{4}$

$\frac{1}{8}$

5 Shade the bar models to complete the equivalent fractions.

a)

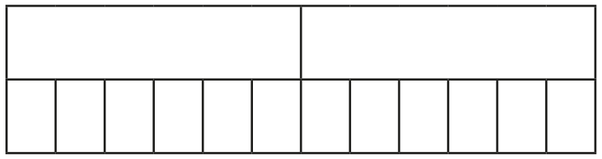

$\frac{1}{2} = \frac{\square}{12}$

b)

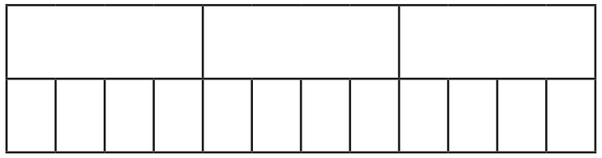

$\frac{1}{3} = \frac{\square}{12}$

c)

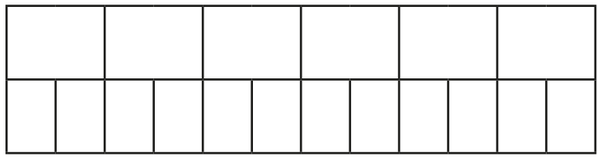

$\frac{1}{6} = \frac{\square}{12}$

6 The bar models represent fractions.

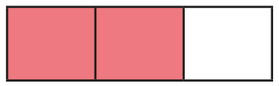

A

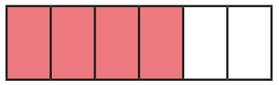

C

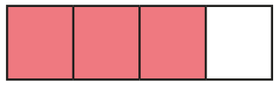

B

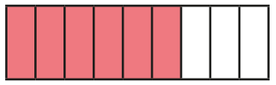

D

Which is the odd one out? _____

Why do you think this?

7

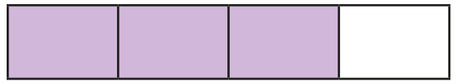

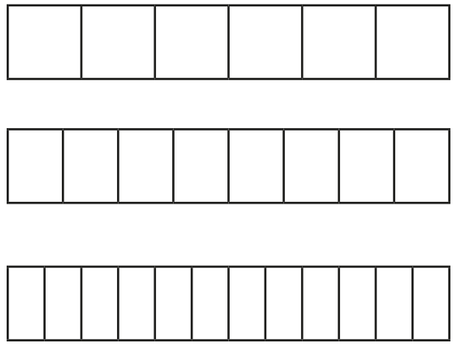

This bar model represents $\frac{3}{4}$

Tick the bar models that can be used to show a fraction that is equivalent to $\frac{3}{4}$

Shade the bar models to support your answers.

Talk to a partner about your answers.

© White Rose Maths 2020